Write each ratio 3 ways.
Please Label!

Name:

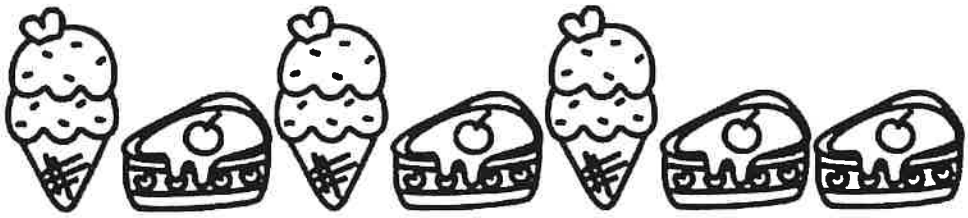

#1

What is the ratio of ice cream cones to pie slices?

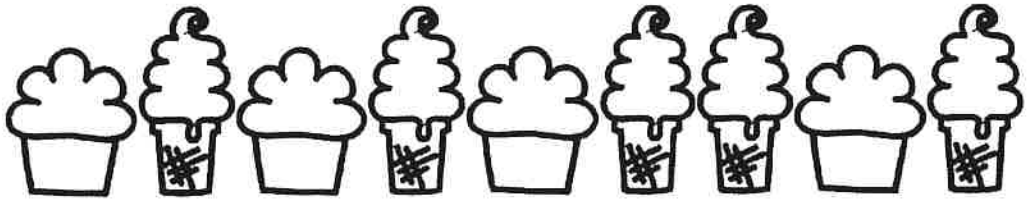

#2

What is the ratio of ice cream cones to cupcakes?

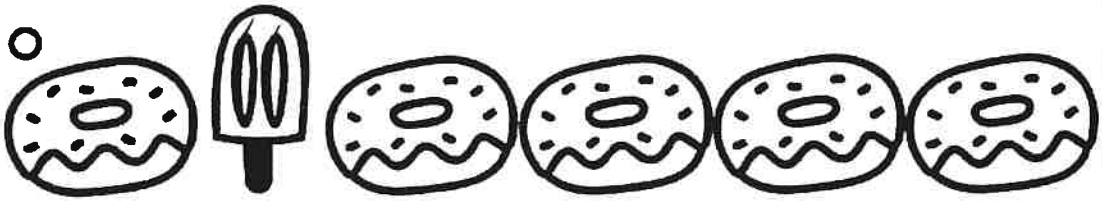

#3

What is the ratio of the donuts to popsicles?

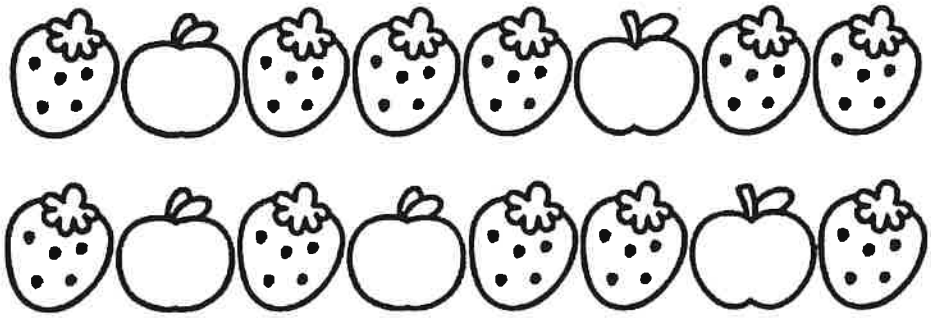

#4

What is the ratio of apples to all of the fruit?

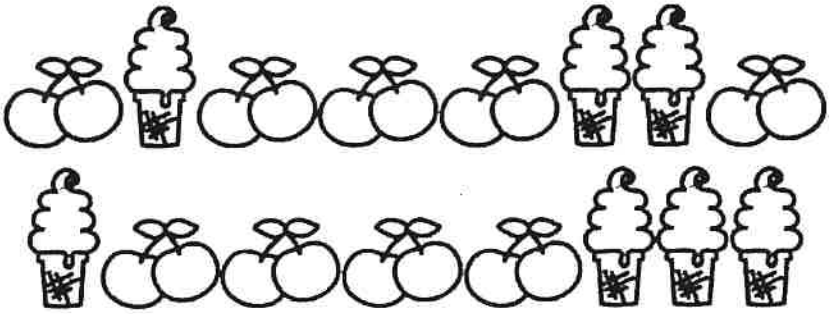

#5

What is the ratio of individual cherries to ice cream cones?

©Beth Van

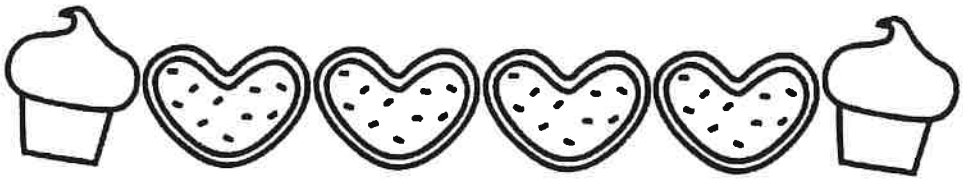

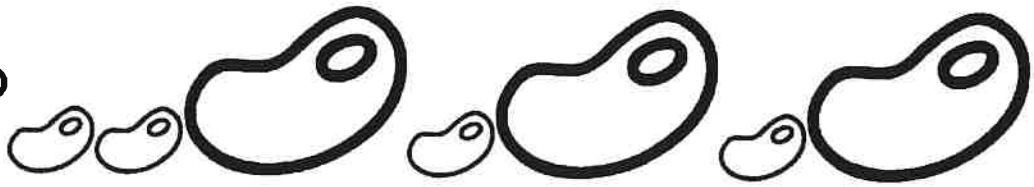

#6

What is the ratio of pastries to cupcakes?

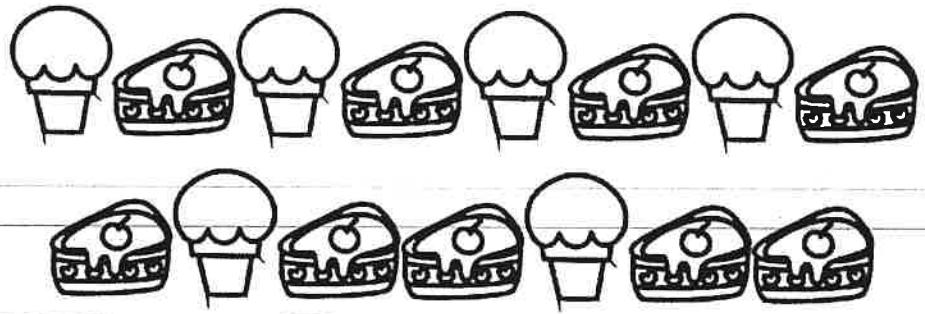

#7

What is the ratio of mini jelly beans to mega jelly beans?

#8

What is the ratio of pie slices to ice cream cones?

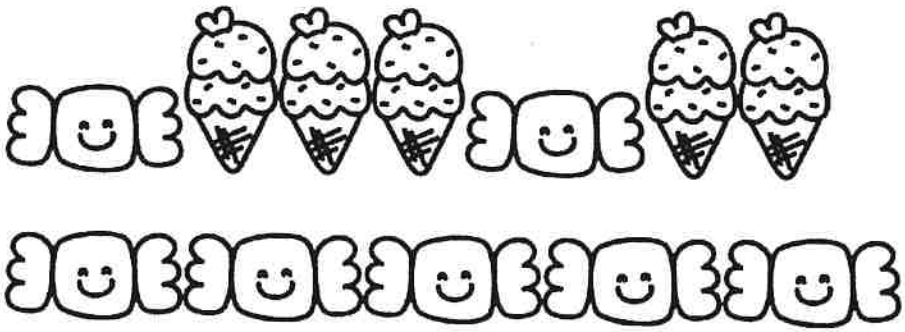

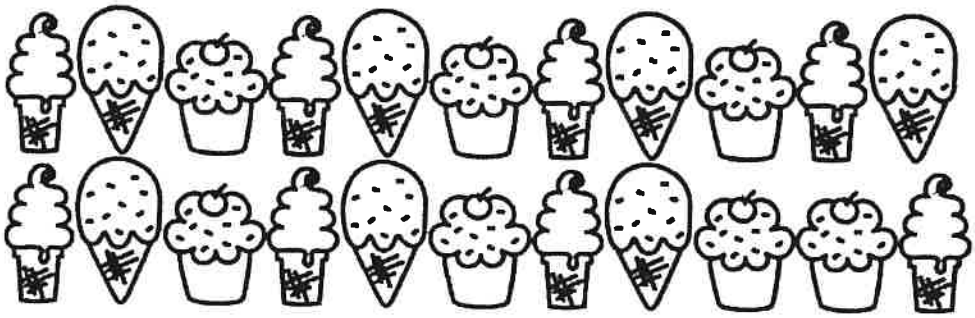

#9

What is the ice cream cones to taffies?

#10

What is the ratio of ice cream cones to cupcakes?

©Beth Van